## Applied Fluid Mechanics

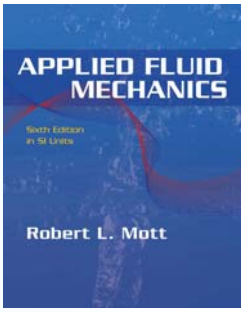


1. The Nature of Fluid and the Study of Fluid Mechanics
2. Viscosity of Fluid
3. Pressure Measurement
4. Forces Due to Static Fluid
5. Buoyancy and Stability
6. Flow of Fluid and Bernoulli's Equation
7. General Energy Equation
8. Reynolds Number, Laminar Flow, Turbulent Flow and Energy Losses Due to Friction

©2005 Pearson Education South Asia Pte Ltd

## Applied Fluid Mechanics

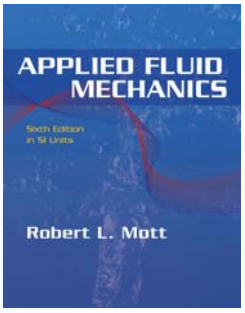


9. Velocity Profiles for Circular Sections and Flow in Noncircular Sections
10. Minor Losses
11. Series Pipeline Systems
12. Parallel Pipeline Systems
13. Pump Selection and Application
14. Open-Channel Flow
15. Flow Measurement
16. Forces Due to Fluids in Motion

©2005 Pearson Education South Asia Pte Ltd

## Applied Fluid Mechanics

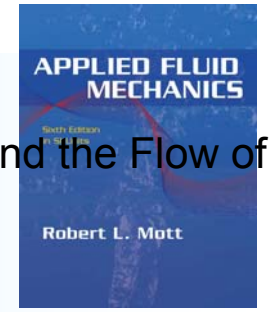


17. Drag and Lift
18. Fans, Blowers, Compressors and the Flow of Gases
19. Flow of Air in Ducts

©2005 Pearson Education South Asia Pte Ltd

## 6. Flow of Fluid and Bernoulli's Equation

### Chapter Objectives

- Define *volume flow rate*, *weight flow rate*, and *mass flow rate* and their units.
- Define *steady flow* and the *principle of continuity*.
- Write the continuity equation, and use it to relate the volume flow rate, area, and velocity of flow between two points in a fluid flow system.
- Describe five types of commercially available pipe and tubing: steel pipe, ductile iron pipe, steel tubing, copper tubing, and plastic pipe and tubing.
- Specify the desired size of pipe or tubing for carrying a given flow rate of fluid at a specified velocity.

©2005 Pearson Education South Asia Pte Ltd

## 6. Flow of Fluid and Bernoulli's Equation

### Chapter Outline

1. Fluid Flow Rate and the Continuity Equation
2. Commercially Available Pipe and Tubing
3. Recommended Velocity of Flow in Pipe and Tubing
4. Conservation of Energy – Bernoulli's Equation
5. Interpretation of Bernoulli's Equation
6. Restrictions on Bernoulli's Equation
7. Applications of Bernoulli's Equation
8. Torricelli's Theorem
9. Flow Due to a Falling Head

©2005 Pearson Education South Asia Pte Ltd

## 6. Flow of Fluid and Bernoulli's Equation

### 6.1 Fluid Flow Rate and the Continuity Equation

- The quantity of fluid flowing in a system per unit time can be expressed by the following three different terms:
- **Q** The *volume flow rate* is the volume of fluid flowing past a section per unit time.
- **W** The *weight flow rate* is the weight of fluid flowing past a section per unit time.
- **M** The *mass flow rate* is the mass of fluid flowing past a section per unit time.

©2005 Pearson Education South Asia Pte Ltd

## 6. Flow of Fluid and Bernoulli's Equation

### 6.1 Fluid Flow Rate and the Continuity Equation

- The most fundamental of these three terms is the volume flow rate *Q*, which is calculated from

$$Q = Av \qquad (6\text{–}1)$$

- where *A* is the area of the section and *v* is the average velocity of flow. The units of *Q* can be derived as follows, using SI units for illustration:

$$Q = Av = \mathrm{m}^2 \times \mathrm{m/s} = \mathrm{m}^3/\mathrm{s}$$

©2005 Pearson Education South Asia Pte Ltd

## 6. Flow of Fluid and Bernoulli's Equation

### 6.1 Fluid Flow Rate and the Continuity Equation

- The weight flow rate *W* is related to *Q* by

$$W = \gamma Q \qquad (6\text{–}2)$$

- where γ is the specific weight of the fluid. The units of *W* are then

$$W = \gamma Q = \mathrm{N/m}^3 \times \mathrm{m}^3/\mathrm{s} = \mathrm{N/s}$$

- The mass flow rate *M* is related to *Q* by

$$M = \rho Q \qquad (6\text{–}3)$$

©2005 Pearson Education South Asia Pte Ltd

## 6. Flow of Fluid and Bernoulli's Equation

### 6.1 Fluid Flow Rate and the Continuity Equation

- The units of *M* are then

$$M = \rho Q = \text{kg/m}^3 \times \text{m}^3/\text{s} = \text{kg/s}$$

- Table 6.1 shows the flow rates.
- Useful conversions are

$$\begin{aligned} 1.0\ \text{L/min} &= 0.06\ \text{m}^3/\text{h} \\ 1.0\ \text{m}^3/\text{s} &= 60\,000\ \text{L/min} \\ 1.0\ \text{gal/min} &= 3.785\ \text{L/min} \\ 1.0\ \text{gal/min} &= 0.2271\ \text{m}^3/\text{h} \\ 1.0\ \text{ft}^3/\text{s} &= 449\ \text{gal/min} \end{aligned}$$

©2005 Pearson Education South Asia Pte Ltd

## 6. Flow of Fluid and Bernoulli's Equation

### 6.1 Fluid Flow Rate and the Continuity Equation

| Symbol | Name | Definition | SI Units | U.S. Customary System Units |
|---|---|---|---|---|
| $Q$ | Volume flow rate | $Q = Av$ | $\text{m}^3/\text{s}$ | $\text{ft}^3/\text{s}$ |
| $W$ | Weight flow rate | $W = \gamma Q$<br>$W = \gamma A v$ | N/s | lb/s |
| $M$ | Mass flow rate | $M = \rho Q$<br>$M = \rho A v$ | kg/s | slugs/s |

©2005 Pearson Education South Asia Pte Ltd

## 6. Flow of Fluid and Bernoulli's Equation

### 6.1 Fluid Flow Rate and the Continuity Equation

- Table 6.2 shows the typical volume flow rates.

| Flow rate | | | Flow rate |
|---|---|---|---|
| $m^3/h$ | (L/min) | | (gal/min) |
| 0.9–7.5 | 15–125 | Reciprocating pumps handling heavy fluids and slurries | 4–33 |
| 0.60–6.0 | 10–100 | Industrial oil hydraulic systems | 3–30 |
| 6.0–36 | 100–600 | Hydraulic systems for mobile equipment | 30–150 |
| 2.4–270 | 40–4500 | Centrifugal pumps in chemical processes | 10–1200 |
| 12–240 | 200–4000 | Flood control and drainage pumps | 50–1000 |
| 2.4–900 | 40–15 000 | Centrifugal pumps handling mine wastes | 10–4000 |
| 108–570 | 1800–9500 | Centrifugal fire-fighting pumps | 500–2500 |

©2005 Pearson Education South Asia Pte Ltd

## 6. Flow of Fluid and Bernoulli's Equation

### Example 6.1

Convert a flow rate of 30 gal/min to $ft^3/s$.

The flow rate is

$$Q = 30\ \text{gal/min}\left(\frac{1.0\ \text{ft}^3/\text{s}}{449\ \text{gal/min}}\right) = 6.68 \times 10^{-2}\ \text{ft}^3/\text{s}$$

©2005 Pearson Education South Asia Pte Ltd

## 6. Flow of Fluid and Bernoulli's Equation

### Example 6.2

Convert a flow rate of 600 L/min to $m^3/s$.

$$Q = 600\ \text{L/min}\left(\frac{1.0\ \text{m}^3/\text{s}}{60\ 000\ \text{L/min}}\right) = 0.010\ \text{m}^3/\text{s}$$

©2005 Pearson Education South Asia Pte Ltd

## 6. Flow of Fluid and Bernoulli's Equation

### Example 6.3

Convert a flow rate of 600 L/min to m3/s.

$$Q = 30\ \text{gal/min}\left(\frac{3.785\ \text{L/min}}{1.0\ \text{gal/min}}\right) = 113.6\ \text{L/min}$$

©2005 Pearson Education South Asia Pte Ltd

## 6. Flow of Fluid and Bernoulli's Equation

### 6.1 Fluid Flow Rate and the Continuity Equation

- The method of calculating the velocity of flow of a fluid in a closed pipe system depends on the *principle of continuity*.

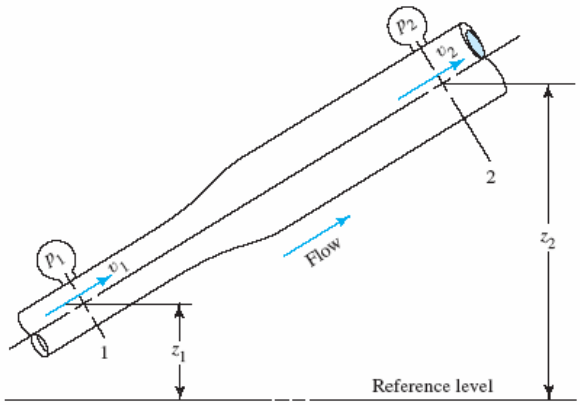

- Fig 6.1 shows the portion of a fluid distribution system showing variations in velocity, pressure, and elevation.
- This can be expressed in terms of the mass flow rate as

$$M_1 = M_2$$

©2005 Pearson Education South Asia Pte Ltd

## 6. Flow of Fluid and Bernoulli's Equation

### 6.1 Fluid Flow Rate and the Continuity Equation

©2005 Pearson Education South Asia Pte Ltd

## 6. Flow of Fluid and Bernoulli's Equation

### 6.1 Fluid Flow Rate and the Continuity Equation

- As M=ρAv, we have

$$\rho_1 A_1 v_1 = \rho_2 A_2 v_2 \qquad (6\text{–}4)$$

- Equation (6–4) is a mathematical statement of the principle of continuity and is called the *continuity equation*.
- It is used to relate the fluid density, flow area, and velocity of flow at two sections of the system in which there is steady flow.
- It is valid for all fluids, whether gas or liquid.

©2005 Pearson Education South Asia Pte Ltd

## 6. Flow of Fluid and Bernoulli's Equation

### 6.1 Fluid Flow Rate and the Continuity Equation

- If the fluid in the pipe in Fig. 6.1 is a liquid that can be considered incompressible, then the terms $\rho_1$ and $\rho_2$ is the same.

$$A_1 v_1 = A_2 v_2$$

- Since $Q = Av$,

$$Q_1 = Q_2$$

- Equation (6–5) is the continuity equation as applied to liquids; it states that for steady flow the volume flow rate is the same at any section.

©2005 Pearson Education South Asia Pte Ltd

## 6. Flow of Fluid and Bernoulli's Equation

### Example 6.4

In Fig. 6.1 the inside diameters of the pipe at sections 1 and 2 are 50 mm and 100 mm, respectively. Water at is flowing with an average velocity of 8 m/s at section 1. Calculate the following:

**(a)** Velocity at section 2
**(b)** Volume flow rate
**(c)** Weight flow rate
**(d)** Mass flow rate

©2005 Pearson Education South Asia Pte Ltd

## 6. Flow of Fluid and Bernoulli's Equation

### Example 6.4

**(a)** Velocity at section 2.

From Eq. (6–5) we have

$$A_1 v_1 = A_2 v_2$$

$$v_2 = v_1\left(\frac{A_1}{A_2}\right)$$

$$A_1 = \frac{\pi D_1^2}{4} = \frac{\pi(50\text{ mm})^2}{4} = 1963\text{ mm}^2$$

$$A_2 = \frac{\pi D_2^2}{4} = \frac{\pi(100\text{ mm})^2}{4} = 7854\text{ mm}^2$$

©2005 Pearson Education South Asia Pte Ltd

## 6. Flow of Fluid and Bernoulli's Equation

### Example 6.4

Then the velocity at section 2 is

$$v_2 = v_1\left(\frac{A_1}{A_2}\right) = \frac{8.0\ \text{m}}{\text{s}} \times \frac{1963\ \text{mm}^2}{7854\ \text{mm}^2} = 2.0\ \text{m/s}$$

Notice that for steady flow of a liquid, as the flow area increases, the velocity decreases.

This is independent of pressure and elevation.

©2005 Pearson Education South Asia Pte Ltd

## 6. Flow of Fluid and Bernoulli's Equation

### Example 6.4

**(b)** Volume flow rate *Q*.

From Table 6.1, $Q = vA$. Because of the principle of continuity we could use the conditions either at section 1 or at section 2 to calculate *Q*. At section 1 we have

$$Q = A_1 v_1 = 1963\ \text{mm}^2 \times \frac{8.0\ \text{m}}{\text{s}} \times \frac{1\ \text{m}^2}{(10^3\ \text{mm})^2} = 0.0157\ \text{m}^3/\text{s}$$

©2005 Pearson Education South Asia Pte Ltd

## 6. Flow of Fluid and Bernoulli's Equation

### Example 6.4

**(c)** Weight flow rate *W.*

From Table 6.1, W = γQ. At 70°C, the specific weight of water is 9.59kN/m$^3$. Then the weight flow rate is

$$W = \gamma Q = \frac{9.59\ \text{kN}}{\text{m}^3} \times \frac{0.0157\ \text{m}^3}{\text{s}} = 0.151\ \text{kN/s}$$

©2005 Pearson Education South Asia Pte Ltd

## 6. Flow of Fluid and Bernoulli's Equation

### Example 6.4

**(d)** Mass flow rate *M.*

From Table 6.1, M = ρQ. At the density of water is 978 kg/m$^3$. Then the mass flow rate is

$$M = \rho Q = \frac{978\ \text{kg}}{\text{m}^3} \times \frac{0.0157\ \text{m}^3}{\text{s}} = 15.36\ \text{kg/s}$$

©2005 Pearson Education South Asia Pte Ltd

## 6. Flow of Fluid and Bernoulli's Equation

### Example 6.5

According to the continuity equation for gases, Eq. (6–4), we have

$$\rho_1 A_1 v_1 = \rho_2 A_2 v_2$$

Then, we can calculate the area of the two sections and solve for $\rho_2$

$$\rho_2 = \rho_1 \left(\frac{A_1}{A_2}\right)\left(\frac{v_1}{v_2}\right)$$

$$A_1 = (30.5\ \text{cm})(30.5\ \text{cm}) = 930.25\ \text{cm}^2$$

$$A_2 = \frac{\pi D_2^2}{4} = \frac{\pi(45.7\ \text{cm})^2}{4} = 1640\ \text{cm}^2$$

©2005 Pearson Education South Asia Pte Ltd

## 6. Flow of Fluid and Bernoulli's Equation

### Example 6.5

(a)Then, the density of the air in the round section is

$$\rho_2 = (1.134\ \text{kg/m}^3)\left(\frac{930.25\ \text{cm}^2}{1640\ \text{cm}^2}\right)\left(\frac{6.1\ \text{m/s}}{4.57\ \text{m/s}}\right)$$

$$\rho_2 = 0.859\ \text{kg/m}^3$$

(b) The weight flow rate can be found at section 1 from . Then, the weight flow rate is

$$W = \gamma_1 A_1 v_1$$

$$W = (11.14\ \text{N/m}^3)(930.25\ \text{cm}^2)\left(\frac{1\ \text{m}^2}{10\ 000\ \text{cm}^2}\right)\left(\frac{6.1\ \text{m}}{\text{s}}\right)$$

$$W = 6.32\ \text{N/s}$$

©2005 Pearson Education South Asia Pte Ltd

## 6. Flow of Fluid and Bernoulli's Equation

### 6.2 Commercially Available Pipe and Tubing

- The nominal sizes for commercially available pipe still refer to an "inch" size even though the transition to the SI system is an international trend.
- For many applications, codes and standards must be followed as established by governmental agencies or organizations such as the following:

*American Water Works Association (AWWA)*
*American Fire Sprinkler Association (AFSA)*
*National Fire Protection Association (NFPA)*
*ASTM International (ASTM) [Formerly American Society for Testing and Materials]*
*NSF International (NSF) [Formerly National Sanitation Foundation]*
*International Association of Plumbing and Mechanical Officials (IAPMO)*
*International Organization for Standardization (ISO)*

©2005 Pearson Education South Asia Pte Ltd

## 6. Flow of Fluid and Bernoulli's Equation

### 6.2.1 Steel Pipe

- General-purpose pipe lines are often constructed of steel pipe.
- Standard pipe sizes are designated by the nominal size and schedule number.
- Schedule numbers are related to the permissible operating pressure of the pipe and to the allowable stress of the steel in the pipe.

©2005 Pearson Education South Asia Pte Ltd

## 6.2.1 Steel Pipe

### *Nominal Pipe Sizes in Metric Units*

- Because of the long experience with manufacturing standard pipe according to the standard schedule numbers, they continue to be used often even when the piping system is specified in metric units.
- The following set of equivalents has been established by the International Standards Organization (ISO).

©2005 Pearson Education South Asia Pte Ltd

6. Flow of Fluid and Bernoulli's Equation

6.2.1 Steel Pipe

| Customary Standard Size (in) | Metric *DN* Size (mm) | Customary Standard Size (in) | Metric *DN* Size (mm) | Customary Standard Size (in) | Metric *DN* Size (mm) |
|---|---|---|---|---|---|
| ⅛ | 6 | 6 | 150 | 30 | 750 |
| ¼ | 8 | 8 | 200 | 32 | 800 |
| ⅜ | 10 | 10 | 250 | 36 | 900 |
| ½ | 15 | 12 | 300 | 40 | 1000 |
| ¾ | 20 | 14 | 350 | 42 | 1100 |
| 1 | 25 | 16 | 400 | 48 | 1200 |
| 1 ¼ | 32 | 18 | 450 | 54 | 1400 |
| 1 ½ | 40 | 20 | 500 | 60 | 1500 |
| 2 | 50 | 22 | 550 | 64 | 1600 |
| 2 ½ | 65 | 24 | 600 | 72 | 1800 |
| 3 | 80 | 26 | 650 | 80 | 2000 |
| 4 | 100 | 28 | 700 | 88 | 2200 |

©2005 Pearson Education South Asia Pte Ltd

## 6. Flow of Fluid and Bernoulli's Equation

### 6.2.2 Steel Tubing

- Standard steel tubing is used in fluid power systems, condensers, heat exchangers, engine fuel systems, and industrial fluid processing systems.
- Sizes are designated by outside diameter and wall thickness.

©2005 Pearson Education South Asia Pte Ltd

## 6. Flow of Fluid and Bernoulli's Equation

### 6.2.3 Copper Tubing

- There are six types of copper tubing offered, and the choice of which to use depends on the application, considering the environment, fluid pressure, and fluid properties.
- Copper tubing is available in either a soft, annealed condition or hard drawn.
- Drawn tubing is stiffer and stronger, maintains a straight form, and can carry higher pressures.
- Annealed tubing is easier to form into coils and other special shapes.

©2005 Pearson Education South Asia Pte Ltd

## 6. Flow of Fluid and Bernoulli's Equation

### 6.2.3 Ductile Iron Pipe

- Water, gas, and sewage lines are often made of ductile iron pipe because of its strength, ductility, and relative ease of handling.
- It has replaced cast iron in many applications.

©2005 Pearson Education South Asia Pte Ltd

## 6. Flow of Fluid and Bernoulli's Equation

### 6.2.3 Plastic Pipe and Tubing

- Plastic pipe and tubing are being used in a wide variety of applications where their light weight, ease of installation, corrosion and chemical resistance, and very good flow characteristics present advantages.

©2005 Pearson Education South Asia Pte Ltd

## 6. Flow of Fluid and Bernoulli's Equation

### 6.2.4 Hydraulic Hose

- Hose materials include butyl rubber, synthetic rubber, silicone rubber, thermoplastic elastomers, and nylon.
- Braided reinforcement may be made from steel wire, Kevlar, polyester, and fabric.
- Industrial applications include steam, compressed air, chemical transfer, coolants, heaters, fuel transfer, lubricants, refrigerants, paper stock, power steering fluids, propane, water, foods, and beverages.

©2005 Pearson Education South Asia Pte Ltd

## 6. Flow of Fluid and Bernoulli's Equation

### 6.3 Recommended Velocity of Flow in Pipe and Tubing

- Many factors affect the selection of a satisfactory velocity of flow in fluid systems.
- Some of the important ones are the type of fluid, the length of the flow system, the type of pipe or tube, the pressure drop that can be tolerated, the devices (such as pumps, valves, etc.) that may be connected to the pipe or tube, the temperature, the pressure, and the noise.

©2005 Pearson Education South Asia Pte Ltd

## 6. Flow of Fluid and Bernoulli's Equation

### 6.3 Recommended Velocity of Flow in Pipe and Tubing

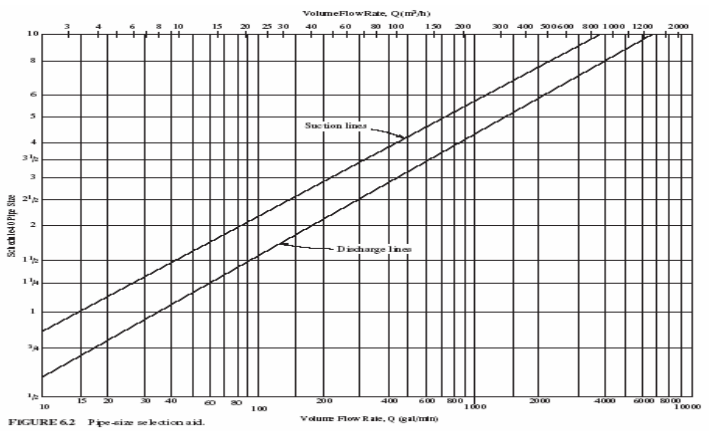

FIGURE 6.2 Pipe-size selection aid.

- The resulting flow velocities from the recommended pipe sizes in Fig. 6.2 are generally lower for the smaller pipes and higher for the larger pipes, as shown for the following data.

| Volume Flow Rate | | Suction Line | | | Discharge Line | | |
|---|---|---|---|---|---|---|---|
| | | Pipe | Velocity | | Pipe | Velocity | |
| gal/min | $m^3/h$ | Size (in) | ft/s | m/s | Size (in) | ft/s | m/s |
| 10 | 2.3 | 1 | 3.7 | 1.1 | ¾ | 6.0 | 1.8 |
| 100 | 22.7 | 2½ | 6.7 | 2.0 | 2 | 9.6 | 2.9 |
| 500 | 114 | 5 | 8.0 | 2.4 | 3½ | 16.2 | 4.9 |
| 2000 | 454 | 8 | 12.8 | 3.9 | 6 | 22.2 | 6.8 |

©2005 Pearson Education South Asia Pte Ltd

## 6. Flow of Fluid and Bernoulli's Equation

### 6.3 Recommended Velocity of Flow in Pipe and Tubing

**Recommended Flow Velocities for Specialized Systems**

©2005 Pearson Education South Asia Pte Ltd

## 6. Flow of Fluid and Bernoulli's Equation

### 6.3 Recommended Velocity of Flow in Pipe and Tubing

- For example, recommended flow velocities for fluid power systems are as follows:

| Type of Service | Recommended Range of Velocity ft/s | m/s |
|---|---|---|
| Suction lines | 2–4 | 0.6–1.2 |
| Return lines | 4–13 | 1.5–4 |
| Discharge lines | 7–18 | 2–5.5 |

©2005 Pearson Education South Asia Pte Ltd

## 6. Flow of Fluid and Bernoulli's Equation

### 6.3 Recommended Velocity of Flow in Pipe and Tubing

- The suction line delivers the hydraulic fluid from the reservoir to the intake port of the pump.
- A discharge line carries the high-pressure fluid from the pump outlet to working components such as actuators or fluid motors.
- A return line carries fluid from actuators, pressure relief valves, or fluid motors back to the reservoir.

©2005 Pearson Education South Asia Pte Ltd

## 6. Flow of Fluid and Bernoulli's Equation

### Example 6.6

Determine the maximum allowable volume flow rate in L/min that can be carried through a standard steel tube with an outside diameter of 1.25*in* and a 0.065 in wall thickness if the maximum velocity is to be 3.0 m/s.

Using the definition of volume flow rate, we have

$$Q = Av$$

$$A = 6.356 \times 10^{-4}\ \text{m}^2 \quad \text{(from Appendix G)}$$

$$Q = (6.356 \times 10^{-4}\ \text{m}^2)(3.0\ \text{m/s}) = 1.907 \times 10^{-3}\ \text{m}^3/\text{s}$$

$$Q = 1.907 \times 10^{-3}\ \text{m}^3/\text{s}\left(\frac{60\,000\ \text{L/min}}{1.0\ \text{m}^3/\text{s}}\right) = 114\ \text{L/min}$$

©2005 Pearson Education South Asia Pte Ltd

## 6. Flow of Fluid and Bernoulli's Equation

### Example 6.7

Because *Q* and *v* are known, the required area can be found from

$$Q = Av$$

$$A = Q/v$$

First, we must convert the volume flow rate to the units of $m^3/s$:

$$Q = 192\ \text{m}^3/\text{h}(1\ \text{h}/3600\ \text{s}) = 0.0533\ \text{m}^3/\text{s}$$

$$A = \frac{Q}{v} = \frac{0.0533\ \text{m}^3/\text{s}}{6.0\ \text{m/s}} = 0.008\,88\ \text{m}^2 = 8.88 \times 10^{-3}\ \text{m}^2$$

©2005 Pearson Education South Asia Pte Ltd

## 6. Flow of Fluid and Bernoulli's Equation

### Example 6.7

This must be interpreted as the *minimum* allowable area because any smaller area would produce a velocity higher than 6.0 m/s. Therefore, we must look in Appendix F for a standard pipe with a flow area just larger than 8.88 x $10^{-3}$ $m^2$. A standard 5-in Schedule 40 steel pipe, with a flow area of 1.291 x $10^{-2} m^2$ is required. The actual velocity of flow when this pipe carries 0.0533 $m^3/s$ of water is

$$v = \frac{Q}{A} = \frac{0.0533\ \mathrm{m^3/s}}{1.291 \times 10^{-2}\ \mathrm{m^2}} = 4.13\ \mathrm{m/s}$$

©2005 Pearson Education South Asia Pte Ltd

## 6. Flow of Fluid and Bernoulli's Equation

### Example 6.7

If the next-smaller pipe (a 4-in Schedule 40 pipe) is used, the velocity is

$$v = \frac{Q}{A} = \frac{0.0533\ \mathrm{m^3/s}}{8.213 \times 10^{-3}\ \mathrm{m^2}} = 6.49\ \mathrm{m/s} \quad \text{(too high)}$$

©2005 Pearson Education South Asia Pte Ltd

## 6. Flow of Fluid and Bernoulli's Equation

### Example 6.8

Entering Fig. 6.2 at Q = 400 gal/min, we select the following:

| | | |
|---|---|---|
| Suction pipe, 4-in Schedule 40: | $A_s = 8.21 \times 10^{-3}\ \text{m}^2$ | (from Appendix F) |
| Discharge pipe, 3-in Schedule 40: | $A_d = 4.77 \times 10^{-3}\ \text{m}^2$ | (from Appendix F) |

The actual average velocity of flow in each pipe is

$$v_s = \frac{Q}{A_s} = \frac{0.025\ \text{m}^3/\text{s}}{8.21 \times 10^{-3}\ \text{m}^2} = 3.05\ \text{m/s}$$

$$v_d = \frac{Q}{A_d} = \frac{0.025\ \text{m}^3/\text{s}}{4.77 \times 10^{-3}\ \text{m}^2} = 5.24\ \text{m/s}$$

©2005 Pearson Education South Asia Pte Ltd

## 6. Flow of Fluid and Bernoulli's Equation

### Example 6.8 - Comments

Although these pipe sizes and velocities should be acceptable in normal service, there are situations where lower velocities are desirable to limit energy losses in the system. Compute the velocities resulting from selecting the next-larger standard Schedule 40 pipe size for both the suction and discharge lines:

| | | |
|---|---|---|
| Suction pipe, 5-in Schedule 40: | $A_s = 1.291 \times 10^{-2}\ \text{m}^2$ | (from Appendix F) |
| Discharge pipe, 3 1/2-in Schedule 40: | $A_d = 6.38 \times 10^{-3}\ \text{m}^2$ | (from Appendix F) |

©2005 Pearson Education South Asia Pte Ltd

## 6. Flow of Fluid and Bernoulli's Equation

### Example 6.8 - Comments

The actual average velocity of flow in each pipe is

$$v_s = \frac{Q}{A_s} = \frac{0.025\ \text{m}^3/\text{s}}{1.291 \times 10^{-2}\ \text{m}^2} = 1.936\ \text{m/s}$$

$$v_d = \frac{Q}{A_d} = \frac{0.025\ \text{m}^3/\text{s}}{6.38 \times 10^{-3}\ \text{m}^2} = 3.92\ \text{m/s}$$

If the pump connections were the 4-in and 3-in sizes from the initial selection, a gradual reducer and gradual enlargement could be designed to connect these pipes to the pump.

©2005 Pearson Education South Asia Pte Ltd

## 6. Flow of Fluid and Bernoulli's Equation

### 6.4 Conservation of Energy – Bernoulli's Equation

- In physics you learned that energy can be neither created nor destroyed, but it can be transformed from one form into another.
- This is a statement of the law of *conservation of energy*.

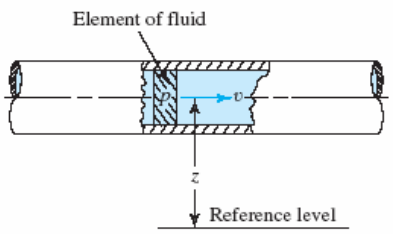

- Fig 6.3 shows the element of a fluid in a pipe.

©2005 Pearson Education South Asia Pte Ltd

## 6. Flow of Fluid and Bernoulli's Equation

### 6.4 Conservation of Energy – Bernoulli's Equation

- There are three forms of energy that are always considered when analyzing a pipe flow problem.

1. *Potential Energy.* Due to its elevation, the potential energy of the element relative to some reference level is

$$PE = wz \qquad (6\text{–}6)$$

where $w$ is the weight of the element.

©2005 Pearson Education South Asia Pte Ltd

## 6. Flow of Fluid and Bernoulli's Equation

### 6.4 Conservation of Energy – Bernoulli's Equation

2. *Kinetic Energy.* Due to its velocity, the kinetic energy of the element is

$$KE = wv^2/2g \qquad (6\text{–}7)$$

3. *Flow Energy.* Sometimes called *pressure energy* or *flow work*, this represents the amount of work necessary to move the element of fluid across a certain section against the pressure $p$. Flow energy is abbreviated FE and is calculated from

$$FE = wp/\gamma \qquad (6\text{–}8)$$

©2005 Pearson Education South Asia Pte Ltd

## 6. Flow of Fluid and Bernoulli's Equation

### 6.4 Conservation of Energy – Bernoulli's Equation

- Equation (6–8) can be derived as follows.
- The work done is

$$\text{Work} = pAL = pV$$

where $V$ is the volume of the element. The weight of the element $w$ is

$$w = \gamma V$$

where γ is the specific weight of the fluid. Then, the volume of the element is

$$V = w/\gamma$$

©2005 Pearson Education South Asia Pte Ltd

## 6. Flow of Fluid and Bernoulli's Equation

### 6.4 Conservation of Energy – Bernoulli's Equation

- And we have Eq. (6-8)

$$\text{Work} = pV = pw/\gamma$$

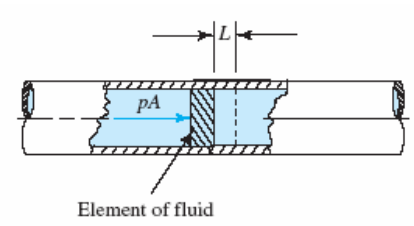

- Fig 6.4 shows the flow energy.

©2005 Pearson Education South Asia Pte Ltd

## 6. Flow of Fluid and Bernoulli's Equation

### 6.4 Conservation of Energy – Bernoulli's Equation

- The total amount of energy of these three forms possessed by the element of fluid is the sum *E*,

$$E = \text{FE} + \text{PE} + \text{KE}$$
$$E = wp/\gamma + wz + wv^2/2g$$

- Each of these terms is expressed in units of energy, which are Newton-meters (Nm) in the SI unit system and foot-pounds (ft-lb) in the U.S. Customary System.

©2005 Pearson Education South Asia Pte Ltd

## 6. Flow of Fluid and Bernoulli's Equation

### 6.4 Conservation of Energy – Bernoulli's Equation

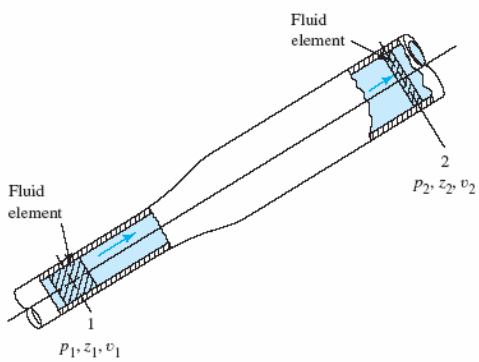

- Fig 6.5 shows the fluid elements used in Bernoulli's equation.

©2005 Pearson Education South Asia Pte Ltd

## 6. Flow of Fluid and Bernoulli's Equation

### 6.4 Conservation of Energy – Bernoulli's Equation

- At section 1 and 2, the total energy is

$$E_1 = \frac{wp_1}{\gamma} + wz_1 + \frac{wv_1^2}{2g}$$

$$E_2 = \frac{wp_2}{\gamma} + wz_2 + \frac{wv_2^2}{2g}$$

- If no energy is added to the fluid or lost between sections 1 and 2, then the principle of conservation of energy requires that

$$E_1 = E_2$$

$$\frac{wp_1}{\gamma} + wz_1 + \frac{wv_1^2}{2g} = \frac{wp_2}{\gamma} + wz_2 + \frac{wv_2^2}{2g}$$

©2005 Pearson Education South Asia Pte Ltd

## 6. Flow of Fluid and Bernoulli's Equation

### 6.4 Conservation of Energy – Bernoulli's Equation

- The weight of the element *w* is common to all terms and can be divided out.
- The equation then becomes

$$\frac{p_1}{\gamma} + z_1 + \frac{v_1^2}{2g} = \frac{p_2}{\gamma} + z_2 + \frac{v_2^2}{2g} \qquad (6\text{–}9)$$

- This is referred to as *Bernoulli's equation*.

©2005 Pearson Education South Asia Pte Ltd

## 6. Flow of Fluid and Bernoulli's Equation

### 6.5 Interpretation of Bernoulli's Equation

- Each term in Bernoulli's equation, Eq. (6–9), resulted from dividing an expression for energy by the weight of an element of the fluid.
- ***Each term in Bernoulli's equation is one form of the energy possessed by the fluid per unit weight of fluid flowing in the system.***
- The units for each term are "energy per unit weight." In the SI system the units are *Nm/N* and in the U.S. Customary System the units are *lb.ft/lb*.

©2005 Pearson Education South Asia Pte Ltd

## 6. Flow of Fluid and Bernoulli's Equation

### 6.5 Interpretation of Bernoulli's Equation

- Specifically,

*$p/\gamma$ is called the pressure head.*
*$z$ is called the elevation head.*
*$v^2/2g$ is called the velocity head.*
*The sum of these three terms is called the total head.*

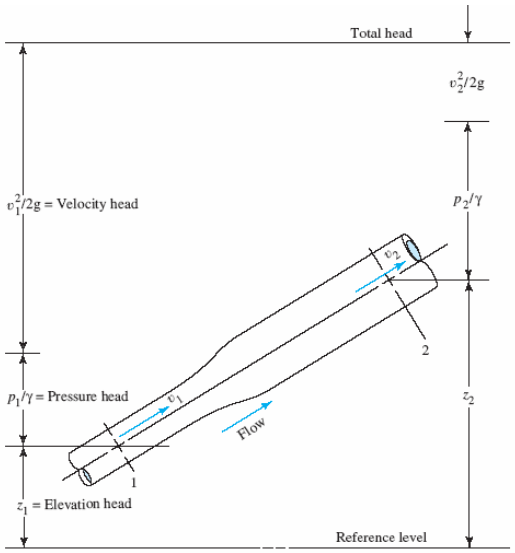

- Fig 6.6 shows the pressure head, elevation head, velocity head, and total head.

©2005 Pearson Education South Asia Pte Ltd

## 6. Flow of Fluid and Bernoulli's Equation

### 6.5 Interpretation of Bernoulli's Equation

©2005 Pearson Education South Asia Pte Ltd

## 6. Flow of Fluid and Bernoulli's Equation

### 6.5 Interpretation of Bernoulli's Equation

- In Fig. 6.6 you can see that the velocity head at section 2 will be less than that at section 1. This can be shown by the continuity equation,

$$A_1 v_1 = A_2 v_2$$
$$v_2 = v_1 (A_1/A_2)$$

- In summary,
- ***Bernoulli's equation accounts for the changes in elevation head, pressure head, and velocity head between two points in a fluid flow system. It is assumed that there are no energy losses or additions between the two points, so the total head remains constant.***

©2005 Pearson Education South Asia Pte Ltd

## 6. Flow of Fluid and Bernoulli's Equation

### 6.6 Restriction on Bernoulli's Equation

- Although Bernoulli's equation is applicable to a large number of practical problems, there are several limitations that must be understood to apply it properly.

1. It is valid only for incompressible fluids because the specific weight of the fluid is assumed to be the same at the two sections of interest.
2. There can be no mechanical devices between the two sections of interest that would add energy to or remove energy from the system, because the equation states that the total energy in the fluid is constant.

©2005 Pearson Education South Asia Pte Ltd

## 6. Flow of Fluid and Bernoulli's Equation

### 6.6 Restriction on Bernoulli's Equation

3. There can be no heat transferred into or out of the fluid.
4. There can be no energy lost due to friction.

- In reality no system satisfies all these restrictions.
- However, there are many systems for which only a negligible error will result when Bernoulli's equation is used.
- Also, the use of this equation may allow a fast estimate of a result when that is all that is required.

©2005 Pearson Education South Asia Pte Ltd

## 6. Flow of Fluid and Bernoulli's Equation

### 6.7 Applications of Bernoulli's Equation

- Below is the procedure for applying bernoulli's equation:

1. Decide which items are known and what is to be found.
2. Decide which two sections in the system will be used when writing Bernoulli'sequation. One section is chosen for which much data is known. The second is usually the section at which something is to be calculated.

©2005 Pearson Education South Asia Pte Ltd

## 6. Flow of Fluid and Bernoulli's Equation

### 6.7 Applications of Bernoulli's Equation

3. Write Bernoulli's equation for the two selected sections in the system. It is important that the equation is written *in the direction of flow*. That is, the flow must proceed *from* the section on the left side of the equation *to* that on the right side.
4. Be explicit when labeling the subscripts for the pressure head, elevation head, and velocity head terms in Bernoulli's equation. You should note where the reference points are on a sketch of the system.
5. Simplify the equation, if possible, by canceling terms that are zero or those that are equal on both sides of the equation.

©2005 Pearson Education South Asia Pte Ltd

## 6. Flow of Fluid and Bernoulli's Equation

### 6.7 Applications of Bernoulli's Equation

6. Solve the equation algebraically for the desired term.
7. Substitute known quantities and calculate the result, being careful to use consistent units throughout the calculation.

©2005 Pearson Education South Asia Pte Ltd

## 6. Flow of Fluid and Bernoulli's Equation

### Example 6.9

In Fig. 6.6, water at 10°C is flowing from section 1 to section 2. At section 1, which is 25 mm in diameter, the gage pressure is 345 kPa and the velocity of flow is 3.0 m/s. Section 2, which is 50 mm in diameter, is 2.0 m above section 1. Assuming there are no energy losses in the system, calculate the pressure $p_2$.

List the items that are known from the problem statement before looking at the next panel.

$D_1 = 25\ \text{mm}$ $\quad v_1 = 3.0\ \text{m/s}$ $\quad z_2 - z_1 = 2.0\ \text{m}$

$D_2 = 50\ \text{mm}$ $\quad p_1 = 345\ \text{kPa(gage)}$

©2005 Pearson Education South Asia Pte Ltd

## 6. Flow of Fluid and Bernoulli's Equation

### Example 6.9

The pressure $p_2$ is to be found. In other words, we are asked to calculate the pressure at section 2, which is different from the pressure at section 1 because there is a change in elevation and flow area between the two sections.

We are going to use Bernoulli's equation to solve the problem. Which two sections should be used when writing the equation?

©2005 Pearson Education South Asia Pte Ltd

## 6. Flow of Fluid and Bernoulli's Equation

### Example 6.9

Now write Bernoulli's equation.

$$\frac{p_1}{\gamma} + z_1 + \frac{v_1^2}{2g} = \frac{p_2}{\gamma} + z_2 + \frac{v_2^2}{2g}$$

The three terms on the left refer to section 1 and the three on the right refer to section 2.

$$\frac{p_1}{\gamma} + z_1 + \frac{v_2^2}{2g} = \frac{p_2}{\gamma} + z_2 + \frac{v_2^2}{2g}$$

$$\frac{p_2}{\gamma} = \frac{p_1}{\gamma} + z_1 + \frac{v_1^2}{2g} - z_2 - \frac{v_2^2}{2g}$$

$$p_2 = \gamma\left(\frac{p_1}{\gamma} + z_1 + \frac{v_1^2}{2g} - z_2 - \frac{v_2^2}{2g}\right)$$

©2005 Pearson Education South Asia Pte Ltd

## 6. Flow of Fluid and Bernoulli's Equation

### Example 6.9

The final solution for $p_2$ should be

$$p_2 = p_1 + \gamma\left(z_1 - z_2 + \frac{v_1^2 - v_2^2}{2g}\right) \qquad (6\text{–}10)$$

The continuity equation is used:

$$A_1 v_1 = A_2 v_2$$
$$v_2 = v_1(A_1/A_2)$$

This is found from

$$A_1 = \pi D_1^2/4 = \pi(25\text{ mm})^2/4 = 491\text{ mm}^2$$
$$A_2 = \pi D_2^2/4 = \pi(50\text{ mm})^2/4 = 1963\text{ mm}^2$$
$$v_2 = v_1(A_1/A_2) = 3.0\text{ m/s}(491\text{ mm}^2/1963\text{ mm}^2) = 0.75\text{ m/s}$$

©2005 Pearson Education South Asia Pte Ltd

## 6. Flow of Fluid and Bernoulli's Equation

### Example 6.9

Now substitute the known values into Eq. (6–10).

$$p_2 = 345\text{ kPa} + \frac{9.81\text{ kN}}{\text{m}^3}\left(-2.0\text{ m} + \frac{(3.0\text{ m/s})^2 - (0.75\text{ m/s})^2}{2(9.81\text{ m/s}^2)}\right)$$

The details of the solution are

$$p_2 = 345\text{ kPa} + \frac{9.81\text{ kN}}{\text{m}^3}\left(-2.0\text{ m} + \frac{(9.0 - 0.563)\text{m}^2/\text{s}^2}{2(9.81)\text{m/s}^2}\right)$$
$$p_2 = 345\text{ kPa} + \frac{9.81\text{ kN}}{\text{m}^3}(-2.0\text{ m} + 0.43\text{ m})$$
$$p_2 = 345\text{ kPa} - 15.4\text{ kN/m}^2 = 345\text{ kPa} - 15.4\text{ kPa}$$
$$p_2 = 329.6\text{ kPa}$$

©2005 Pearson Education South Asia Pte Ltd

## 6. Flow of Fluid and Bernoulli's Equation

### Example 6.9

The pressure $p_2$ is a gage pressure because it was computed relative to $p_1$, which was also a gage pressure. In later problem solutions, we will assume the pressures to be gage unless otherwise stated.

©2005 Pearson Education South Asia Pte Ltd

## 6. Flow of Fluid and Bernoulli's Equation

### 6.7.1 Tanks, Reservoirs and Nozzles Exposed to the Atmosphere

- ***When the fluid at a reference point is exposed to the atmosphere, the pressure is zero and the pressure head term can be cancelled from Bernoulli's equation.***

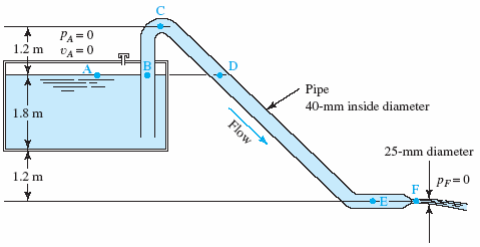

- Fig 6.7 shows the siphon.

©2005 Pearson Education South Asia Pte Ltd

## 6. Flow of Fluid and Bernoulli's Equation

### 6.7.1 Tanks, Reservoirs and Nozzles Exposed to the Atmosphere

- The tank from which the fluid is being drawn can be assumed to be quite large compared to the size of the flow area inside the pipe.
- ***The velocity head at the surface of a tank or reservoir is considered to be zero and it can be cancelled from Bernoulli's equation.***

©2005 Pearson Education South Asia Pte Ltd

## 6. Flow of Fluid and Bernoulli's Equation

### 6.7.2 When Both Reference Points Are in the Same Pipe

- ***When the two points of reference for Bernoulli's equation are both inside a pipe of the same size, the velocity head terms on both sides of the equation are equal and can be cancelled.***

©2005 Pearson Education South Asia Pte Ltd

## 6. Flow of Fluid and Bernoulli's Equation

### 6.7.3 When Elevation Are Equal at Both Reference Point

- ***When the two points of reference for Bernoulli's equation are both at the same elevation, the elevation head terms $z_1$ and $z_2$ are equal and can be cancelled.***

©2005 Pearson Education South Asia Pte Ltd

## 6. Flow of Fluid and Bernoulli's Equation

### Example 6.10

Figure 6.7 shows a siphon that is used to draw water from a swimming pool. The pipe that makes up the siphon has an inside diameter of 40 mm and terminates with a 25-mm diameter nozzle. Assuming that there are no energy losses in the system, calculate the volume flow rate through the siphon and the pressure at points B–E.

©2005 Pearson Education South Asia Pte Ltd

## 6. Flow of Fluid and Bernoulli's Equation

### Example 6.10

The first step in this problem solution is to calculate the volume flow rate *Q*, using Bernoulli's equation. The two most convenient points to use for this calculation are A and F. What is known about point A?

Point A is the free surface of the water in the pool. Therefore, $p_A = 0Pa$. Also, because the surface area of the pool is very large, the velocity of the water at the surface is very nearly zero. Therefore, we will assume $v_A = 0$.

©2005 Pearson Education South Asia Pte Ltd

## 6. Flow of Fluid and Bernoulli's Equation

### Example 6.10

Point F is in the free stream of water outside the nozzle. Because the stream is exposed to atmospheric pressure, the pressure $p_F$ = 0 Pa. We also know that point F is 3.0 m below point A.

$$\frac{p_A}{\gamma} + z_A + \frac{v_A^2}{2g} = \frac{p_F}{\gamma} + z_F + \frac{v_F^2}{2g}$$

Because $p_A$ = 0Pa,$p_F$ = 0Pa , and $v_A$ is approximately zero, we can cancel the from the equation. What remains is

$$\cancelto{0}{\frac{p_A}{\gamma}} + z_A + \cancelto{0}{\frac{v_A^2}{2g}} = \cancelto{0}{\frac{p_F}{\gamma}} + z_F + \frac{v_F^2}{2g}$$

$$z_A = z_F + \frac{v_F^2}{2g}$$

©2005 Pearson Education South Asia Pte Ltd

## 6. Flow of Fluid and Bernoulli's Equation

### Example 6.10

The objective is to calculate the volume flow rate, which depends on the velocity.

$$v_F = \sqrt{(z_A - z_F)2g}$$

The result is

$$v_F = \sqrt{(3.0\ \text{m})(2)(9.81\ \text{m/s}^2)} = \sqrt{58.9}\ \text{m/s} = 7.67\ \text{m/s}$$

Using the continuing equation , compute the volume flow rate.

$$Q = A_F v_F$$

$$v_F = 7.67\ \text{m/s}$$

$$A_F = \pi(25\ \text{mm})^2/4 = 491\ \text{mm}^2$$

$$Q = 491\ \text{mm}^2\left(\frac{7.67\ \text{m}}{\text{s}}\right)\left(\frac{1\ \text{m}^2}{10^6\ \text{mm}^2}\right) = 3.77 \times 10^{-3}\ \text{m}^3/\text{s}$$

©2005 Pearson Education South Asia Pte Ltd

## 6. Flow of Fluid and Bernoulli's Equation

### Example 6.10

Points A and B are the best. As shown in the previous panels, using point A allows the equation to be simplified greatly, and because we are looking for $p_B$, we must choose point B. Write Bernoulli's equation for points A and B, simplify it as before, and solve for $p_B$.

$$\cancelto{0}{\frac{p_A}{\gamma}} + z_A + \cancelto{0}{\frac{v_A^2}{2g}} = \frac{p_B}{\gamma} + z_B + \frac{v_B^2}{2g}$$

Because $p_A = 0$ and $v_A = 0$, we have

$$z_A = \frac{p_B}{\gamma} + z_B + \frac{v_B^2}{2g}$$

$$p_B = \gamma[(z_A - z_B) - v_B^2/2g] \qquad (6\text{–}11)$$

©2005 Pearson Education South Asia Pte Ltd

## 6. Flow of Fluid and Bernoulli's Equation

### Example 6.10

We can calculate $v_A$ by using the continuity equation:

$$Q = A_B v_B$$
$$v_B = Q/A_B$$

$$Q = 3.77 \times 10^{-3}\ \mathrm{m^3/s}$$
$$A_B = 1.257 \times 10^{-3}\ \mathrm{m^2} \qquad \text{(from Appendix J)}$$
$$v_B = \frac{3.77 \times 10^{-3}\ \mathrm{m^3}}{\mathrm{s}} \times \frac{1}{1.257 \times 10^{-3}\ \mathrm{m^2}} = 3.00\ \mathrm{m/s}$$

©2005 Pearson Education South Asia Pte Ltd

## 6. Flow of Fluid and Bernoulli's Equation

### Example 6.10

The pressure at point B is

$$p_B = \gamma[(z_A - z_B) - v_B^2/2g]$$
$$\frac{v_B^2}{2g} = \frac{(3.00)^2\ \mathrm{m^2}}{\mathrm{s^2}} \times \frac{\mathrm{s^2}}{(2)(9.81)\ \mathrm{m}} = 0.459\ \mathrm{m}$$
$$p_B = (9.81\ \mathrm{kN/m^3})(0 - 0.459\ \mathrm{m})$$
$$p_B = -4.50\ \mathrm{kN/m^2}$$
$$p_B = -4.50\ \mathrm{kPa}$$

The negative sign indicates that $p_B$ is 4.50 kPa below atmospheric pressure. Notice that when we deal with fluids in motion, the concept that points on the same level have the same pressure does *not* apply as it does with fluids at rest.

©2005 Pearson Education South Asia Pte Ltd

## 6. Flow of Fluid and Bernoulli's Equation

### Example 6.10

The next three panels present the solutions for the pressures $p_C$, $p_D$, and $p_E$, which can be found in a manner very similar to that used for $p_B$. Complete the solution for $p_C$ before looking at the next panel.
The answer is $p_C$ = -16.27kPa. We use Bernoulli's equation.

$$\cancelto{0}{\frac{p_A}{\gamma}} + z_A + \cancelto{0}{\frac{v_A^2}{2g}} = \frac{p_C}{\gamma} + z_C + \frac{v_C^2}{2g}$$

©2005 Pearson Education South Asia Pte Ltd

## 6. Flow of Fluid and Bernoulli's Equation

### Example 6.10

Because $p_A$ = 0 and $v_A$ = 0, the pressure at point C is

$$z_A = \frac{p_C}{\gamma} + z_C + \frac{v_C^2}{2g}$$

$$p_C = \gamma[(z_A - z_C) - v_C^2/2g]$$

$$z_A - z_C = -1.2 \text{ m} \quad \text{(negative, because } z_C \text{ is greater than } z_A\text{)}$$

$$v_C = v_B = 3.00 \text{ m/s} \quad \text{(because } A_C = A_B\text{)}$$

$$\frac{v_C^2}{2g} = \frac{v_B^2}{2g} = 0.459 \text{ m}$$

$$p_C = (9.81 \text{ kN/m}^3)(-1.2 \text{ m} - 0.459 \text{ m})$$

$$p_C = -16.27 \text{ kN/m}^2$$

$$p_C = -16.27 \text{ kPa}$$

©2005 Pearson Education South Asia Pte Ltd

## 6. Flow of Fluid and Bernoulli's Equation

### Example 6.10

The pressure at point E is 24.93 kPa. We use Bernoulli's equation:

$$\cancel{\frac{p_A}{\gamma}}^{\,0} + z_A + \cancel{\frac{v_A^2}{2g}}^{\,0} = \frac{p_E}{\gamma} + z_E + \frac{v_E^2}{2g}$$

Because $p_A = 0$ and $v_A = 0$, we have

$$z_A = \frac{p_E}{\gamma} + z_E + \frac{v_E^2}{2g}$$

©2005 Pearson Education South Asia Pte Ltd

## 6. Flow of Fluid and Bernoulli's Equation

### Example 6.10

$$p_E = \gamma[(z_A - z_E) - v_E^2/2g]$$

$$z_A - z_E = +3.0\ \text{m}$$

$$v_E = v_B = 3.00\ \text{m/s}$$

$$\frac{v_E^2}{2g} = \frac{v_B^2}{2g} = 0.459\ \text{m}$$

$$p_E = (9.81\ \text{kN/m}^3)(3.0\ \text{m} - 0.459\ \text{m})$$

$$p_E = 24.93\ \text{kN/m}^2$$

$$p_E = 24.93\ \text{kPa}$$

©2005 Pearson Education South Asia Pte Ltd

## 6. Flow of Fluid and Bernoulli's Equation

### 6.7.3 When Elevation Are Equal at Both Reference Point

***SUMMARY OF THE RESULTS***

1. The velocity of flow from the nozzle, and therefore the volume flow rate delivered by the siphon, depends on the elevation difference between the free surface of the fluid and the outlet of the nozzle.
2. The pressure at point B is below atmospheric pressure even though it is on the same level as point A, which is exposed to the atmosphere. In Eq. (6–11), Bernoulli's equation shows that the pressure head at B is decreased by the amount of the velocity head. That is, some of the energy is converted to kinetic energy, resulting in a lower pressure at B.

©2005 Pearson Education South Asia Pte Ltd

## 6. Flow of Fluid and Bernoulli's Equation

### 6.7.3 When Elevation Are Equal at Both Reference Point

***SUMMARY OF THE RESULTS***

- When steady flow exists, the velocity of flow is the same at all points where the pipe size is the same.
- The pressure at point C is the lowest in the system because point C is at the highest elevation.
- The pressure at point D is the same as that at point B because both are on the same elevation and the velocity head at both points is the same.
- The pressure at point E is the highest in the system because point E is at the lowest elevation.

©2005 Pearson Education South Asia Pte Ltd

## 6. Flow of Fluid and Bernoulli's Equation

### 6.7.4 Venturi Meters and Other Closed Systems with Unknown Velocities

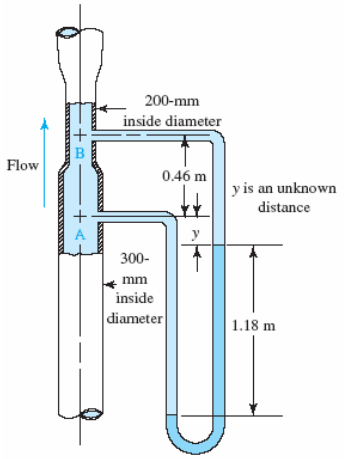

- Figure 6.8 shows a device called a *venturi meter* that can be used to measure the velocity of flow in a fluid flow system.

©2005 Pearson Education South Asia Pte Ltd

## 6. Flow of Fluid and Bernoulli's Equation

### 6.7.4 Venturi Meters and Other Closed Systems with Unknown Velocities

- The analysis of such a device is based on the application of Bernoulli's equation.
- The reduced-diameter section at B causes the velocity of flow to increase there with a corresponding decrease in the pressure.
- It will be shown that the velocity of flow is dependent on the *difference* in pressure between points A and B. Therefore, a differential manometer as shown is convenient to use.

©2005 Pearson Education South Asia Pte Ltd

## 6. Flow of Fluid and Bernoulli's Equation

### Example 6.11

The venturi meter shown in Fig. 6.8 carries water at 60°C. The specific gravity of the gage fluid in the manometer is 1.25. Calculate the velocity of flow at section A and the volume flow rate of water.

The problem solution will be shown in the steps outlined at the beginning of this section but the programmed technique will not be used.

©2005 Pearson Education South Asia Pte Ltd

## 6. Flow of Fluid and Bernoulli's Equation

### Example 6.11

1. *Decide what items are known and what is to be found.* The elevation difference between points A and B is known. The manometer allows the determination of the difference in pressure between points A and B. The sizes of the sections at A and B are known. The velocity is not known at any point in the system and the velocity at point A was specifically requested.
2. *Decide on sections of interest.* Points A and B are the obvious choices.

©2005 Pearson Education South Asia Pte Ltd

## 6. Flow of Fluid and Bernoulli's Equation

### Example 6.11

3. *Write Bernoulli's equation* between points A and B:

$$\frac{p_A}{\gamma} + z_A + \frac{v_A^2}{2g} = \frac{p_B}{\gamma} + z_B + \frac{v_B^2}{2g}$$

4. *Simplify the equation*, if possible, by eliminating terms that are zero or terms that are equal on both sides of the equation. No simplification can be done here.

©2005 Pearson Education South Asia Pte Ltd

## 6. Flow of Fluid and Bernoulli's Equation

### Example 6.11

5. *Solve the equation algebraically for the desired term.* This step will require significant effort. First, note that *both* of the velocities are unknown. However, we can find the difference in pressures between A and B and the elevation difference is known. Therefore, it is convenient to bring both pressure terms and both elevation terms onto the left side of the equation in the form of differences. Then the two velocity terms can be moved to the right side. The result is

$$\frac{p_A - p_B}{\gamma} + (z_A - z_B) = \frac{v_B^2 - v_A^2}{2g} \qquad (6\text{–}12)$$

©2005 Pearson Education South Asia Pte Ltd

## 6. Flow of Fluid and Bernoulli's Equation

### Example 6.11

6. *Calculate the result.* Several steps are required. The elevation difference is

$$z_A - z_B = -0.46\ \text{m} \qquad (6\text{–}13)$$

The value is negative because B is higher than A. This value will be used in Eq. (6–12) later. The pressure-head difference term can be evaluated by writing the equation for the manometer. We will use $\gamma_g$ for the specific weight of the gage fluid, where

$$\gamma_g = 1.25(\gamma_w \text{ at } 4°\text{C}) = 1.25(9.81\ \text{kN/m}^3) = 12.26\ \text{kN/m}^3$$

©2005 Pearson Education South Asia Pte Ltd

## 6. Flow of Fluid and Bernoulli's Equation

### Example 6.11

A new problem occurs here because the data in Fig. 6.8 do not include the vertical distance from point A to the level of the gage fluid in the right leg of the manometer. We will show that this problem will be eliminated by simply calling this unknown distance *y* or any other variable name. Now we can write the manometer equation starting at A:

$$p_A + \gamma(y) + \gamma(1.18\ \text{m}) - \gamma_g(1.18\ \text{m}) - \gamma(y) - \gamma(0.46\ \text{m}) = p_B$$

©2005 Pearson Education South Asia Pte Ltd

## 6. Flow of Fluid and Bernoulli's Equation

### Example 6.11

Note that the two terms containing the unknown *y* variable can be cancelled out. Solving for the pressure difference, we find

$$p_A - p_B = \gamma(0.46\,\text{m} - 1.18\,\text{m}) + \gamma_g(1.18\,\text{m})$$

$$p_A - p_B = \gamma(-0.72\,\text{m}) + \gamma_g(1.18\,\text{m})$$

$$\frac{p_A - p_B}{\gamma} = -0.72\,\text{m} + \frac{\gamma_g(1.18\,\text{m})}{\gamma}$$

$$= -0.72\,\text{m} + \frac{12.26\,\text{kN/m}^3\,(1.18\,\text{m})}{9.65\,\text{kN/m}^3}$$

$$(p_A - p_B)/\gamma = -0.72\,\text{m} + 1.50\,\text{m} = 0.78\,\text{m} \qquad (6\text{–}14)$$

©2005 Pearson Education South Asia Pte Ltd

## 6. Flow of Fluid and Bernoulli's Equation

### Example 6.11

The entire left side of Eq. (6–12) has now been evaluated. Note, however, that there are still *two* unknowns on the right side, $v_A$ and $v_B$. We can eliminate one unknown by finding another independent equation that relates these two variables. A convenient equation is the *continuity equation*,

$$A_A v_A = A_B v_B$$

$$v_B = v_A(A_A/A_B)$$

$$v_B = v_A(7.069 \times 10^{-2}/3.142 \times 10^{-2}) = 2.25 v_A$$

$$v_B^2 = 5.06\, v_A^2$$

$$v_B^2 - v_A^2 = 5.06\, v_A^2 - v_A^2 = 4.06\, v_A^2 \qquad (6\text{–}15)$$

©2005 Pearson Education South Asia Pte Ltd

## 6. Flow of Fluid and Bernoulli's Equation

### Example 6.11

We can now take these results, the elevation head difference [Eq. (6–13)] and the pressure head difference [Eq. (6–14)], back into Eq. (6–12) and complete the solution. Equation (6–12) becomes

$$0.78\,\text{m} - 0.46\,\text{m} = 4.06\,v_A^2/2g$$

$$v_A = \sqrt{\frac{2g(0.32\,\text{m})}{4.06}} = \sqrt{\frac{2(9.81\,\text{m/s}^2)(0.32\,\text{m})}{4.06}}$$

$$v_A = 1.24\,\text{m/s}$$

$$Q = A_A v_A = (7.069 \times 10^{-2}\,\text{m}^2)(1.24\,\text{m/s}) = 8.77 \times 10^{-2}\,\text{m}^3/\text{s}$$

©2005 Pearson Education South Asia Pte Ltd

## 6. Flow of Fluid and Bernoulli's Equation

### 6.8 Torricelli's Theorem

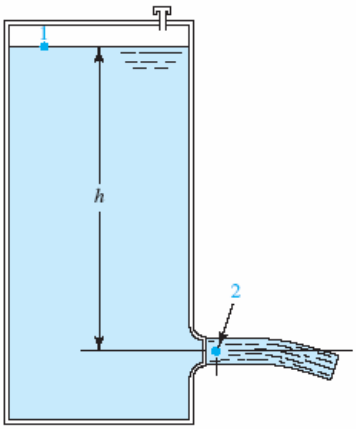

- Fig 6.9 shows the flow from a tank.

©2005 Pearson Education South Asia Pte Ltd

## 6. Flow of Fluid and Bernoulli's Equation

### 6.8 Torricelli's Theorem

- Fluid is flowing from the side of a tank through a smooth, rounded nozzle.
- To determine the velocity of flow from the nozzle, write Bernoulli's equation between a reference point on the fluid surface and a point in the jet issuing from the nozzle:

$$\frac{p_1}{\gamma} + z_1 + \frac{v_1^2}{2g} = \frac{p_2}{\gamma} + z_2 + \frac{v_2^2}{2g}$$

$$\cancelto{0}{\frac{p_1}{\gamma}} + z_1 + \cancelto{0}{\frac{v_1^2}{2g}} = \cancelto{0}{\frac{p_2}{\gamma}} + z_2 + \frac{v_2^2}{2g}$$

$$v_2 = \sqrt{2g(z_1 - z_2)}$$

$$v_2 = \sqrt{2gh} \qquad (6\text{–}16)$$

©2005 Pearson Education South Asia Pte Ltd

## 6. Flow of Fluid and Bernoulli's Equation

### 6.8 Torricelli's Theorem

- Equation (6–16) is called *Torricelli's theorem* in honor of Evangelista Torricelli, who discovered it in approximately 1645.

©2005 Pearson Education South Asia Pte Ltd

## 6. Flow of Fluid and Bernoulli's Equation

### Example 6.12

For the tank shown in Fig. 6.9, compute the velocity of flow from the nozzle for a fluid depth *h* of 3.00 m.

This is a direct application of Torricelli's theorem:

$$v_2 = \sqrt{2gh} = \sqrt{(2)(9.81\ \text{m/s}^2)(3.0\ \text{m})} = 7.67\ \text{m/s}$$

©2005 Pearson Education South Asia Pte Ltd

## 6. Flow of Fluid and Bernoulli's Equation

### Example 6.13

For the tank shown in Fig. 6.9, compute the velocity of flow from the nozzle and the volume flow rate for a range of depth from 3.0 m to 0.50 m in steps of 0.50 m. The diameter of the jet at the nozzle is 50 mm.

The same procedure used in Example Problem 6.12 can be used to determine the velocity at any depth. So, at h = 30m, $v_2$ = 7.67 m/s. The volume flow rate is computed by multiplying this velocity by the area of the jet:

$$A_j = 1.963 \times 10^{-3}\ \text{m}^2\ \text{(from Appendix J)}$$

©2005 Pearson Education South Asia Pte Ltd

## 6. Flow of Fluid and Bernoulli's Equation

### Example 6.13

Then,

$$Q = A_j v_2 = (1.963 \times 10^{-3}\,\mathrm{m}^2)(7.67\,\mathrm{m/s}) = 1.51 \times 10^{-2}\,\mathrm{m}^3/2$$

Using the same procedure, we compute the following data:

| Depth $h$ (m) | $v_2$(m/s) | $Q$ (m$^3$/s) |
|---|---|---|
| 3.0 | 7.67 | $1.51 \times 10^{-2}$ |
| 2.5 | 7.00 | $1.38 \times 10^{-2}$ |
| 2.0 | 6.26 | $1.23 \times 10^{-2}$ |
| 1.5 | 5.42 | $1.07 \times 10^{-2}$ |
| 1.0 | 4.43 | $0.87 \times 10^{-2}$ |
| 0.5 | 3.13 | $0.61 \times 10^{-2}$ |

©2005 Pearson Education South Asia Pte Ltd

## 6. Flow of Fluid and Bernoulli's Equation

### Example 6.13

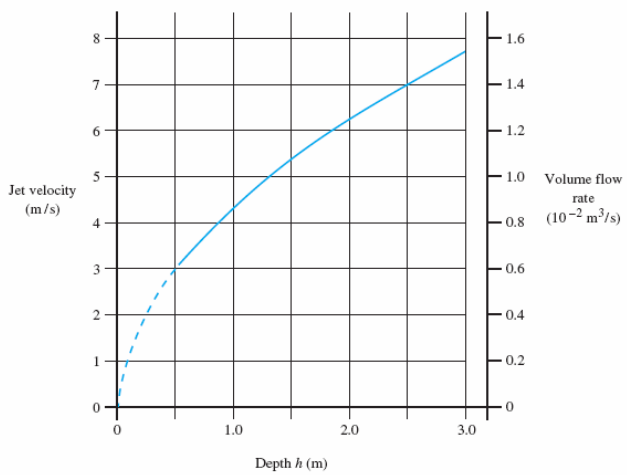

Figure 6.10 is a plot of velocity and volume flow rate versus depth.

©2005 Pearson Education Sc...

## 6. Flow of Fluid and Bernoulli's Equation

### 6.8 Torricelli's Theorem

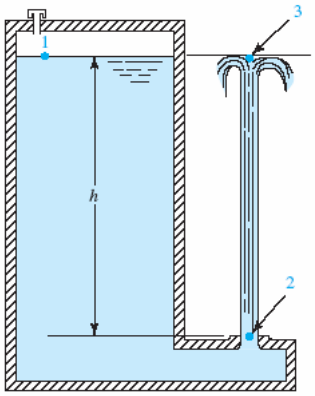

- Another interesting application of Torricelli's theorem is shown in Fig. 6.11, in which a jet of fluid is shooting upward.

©2005 Pearson Education South Asia Pte Ltd

## 6. Flow of Fluid and Bernoulli's Equation

### 6.8 Torricelli's Theorem

- If no energy losses occur, the jet will reach a height equal to the elevation of the free surface of the fluid in the tank.
- Of course, at this height the velocity in the stream is zero. This can be demonstrated using Bernoulli's equation.
- First obtain an expression for the velocity of the jet at point 2:

$$\cancelto{0}{\frac{p_1}{\gamma}} + z_1 + \cancelto{0}{\frac{v_1^2}{2g}} = \cancelto{0}{\frac{p_2}{\gamma}} + z_2 + \frac{v_2^2}{2g}$$

$$v_2 = \sqrt{2gh}$$

©2005 Pearson Education South Asia Pte Ltd

## 6. Flow of Fluid and Bernoulli's Equation

### 6.8 Torricelli's Theorem

- If no energy losses occur, the jet will reach a height equal to the elevation of the free surface of the fluid in the tank.
- Of course, at this height the velocity in the stream is zero. This can be demonstrated using Bernoulli's equation.
- First obtain an expression for the velocity of the jet at point 2:

$$\cancelto{0}{\frac{p_1}{\gamma}} + z_1 + \cancelto{0}{\frac{v_1^2}{2g}} = \cancelto{0}{\frac{p_2}{\gamma}} + z_2 + \frac{v_2^2}{2g}$$

$$v_2 = \sqrt{2gh}$$

©2005 Pearson Education South Asia Pte Ltd

## 6. Flow of Fluid and Bernoulli's Equation

### 6.8 Torricelli's Theorem

- Now, write Bernoulli's equation between point 2 and point 3 at the level of the free surface of the fluid, but in the fluid stream:

$$\cancelto{0}{\frac{p_2}{\gamma}} + z_2 + \frac{v_2^2}{2g} = \cancelto{0}{\frac{p_3}{\gamma}} + z_3 + \frac{v_3^2}{2g}$$

$$v_3 = \sqrt{v_2^2 + 2g(z_2 - z_3)}$$

- From Eq. (6–16), $v_2^2 = 2gh$. Also, $(z_2 - z_1)$. Then,

$$v_3 = \sqrt{2gh + 2g(-h)} = 0$$

©2005 Pearson Education South Asia Pte Ltd

## 6. Flow of Fluid and Bernoulli's Equation

### 6.8 Torricelli's Theorem

- This result verifies that the stream just reaches the height of the free surface of the fluid in the tank.
- To make a jet go higher (as with some decorative fountains, for example), a greater pressure can be developed above the fluid in the reservoir or a pump can be used to develop a higher pressure.

©2005 Pearson Education South Asia Pte Ltd

## 6. Flow of Fluid and Bernoulli's Equation

### Example 6.14

First, use Bernoulli's equation to obtain an expression for the velocity of flow from the nozzle as a function of the air pressure.

$$\frac{p_1}{\gamma} + z_1 + \cancelto{0}{\frac{v_1^2}{2g}} = \cancelto{0}{\frac{p_2}{\gamma}} + z_2 + \frac{v_2^2}{2g}$$

$$v_2 = \sqrt{2g[(p_1/\gamma) + (z_1 - z_2)]}$$

$$v_2 = \sqrt{2g[(p_1/\gamma) + h]} \qquad (6\text{–}17)$$

©2005 Pearson Education South Asia Pte Ltd

## 6. Flow of Fluid and Bernoulli's Equation

### Example 6.14

Then, in this problem, if we want a height of 12.2 m and *h*=1.83 m,

$$p_1/\gamma + h = 12.2 \text{ m}$$

$$p_1/\gamma = 12.2 \text{ m} - h = 12.2 \text{ m} - 1.83 \text{ m} = 10.37 \text{ m}$$

$$p_1 = \gamma(10.37 \text{ m})$$

$$p_1 = (9.8 \text{ kN/m}^3)(10.37 \text{ m})$$

$$p_1 = 101.63 \text{ kN/m}^2 = 101.63 \text{ kPa}$$

©2005 Pearson Education South Asia Pte Ltd

## 6. Flow of Fluid and Bernoulli's Equation

### 6.9 Flow Due to Falling Head

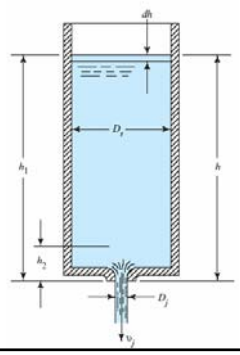

- Figure 6.13 shows a tank with a smooth, well-rounded nozzle in the bottom through which fluid is discharging.
- For a given depth of fluid *h*, Torricelli's theorem tells us that the velocity of flow in the jet is

$$v_j = \sqrt{2gh}$$

©2005 Pearson Education South Asia Pte Ltd

## 6. Flow of Fluid and Bernoulli's Equation

### 6.9 Flow Due to Falling Head

- In a small amount of time *dt*, the volume of fluid flowing through the nozzle is

$$\text{Volume flowing} = Q(dt) = A_j v_j(dt) \qquad (6\text{–}18)$$

- Meanwhile, because fluid is leaving the tank, the fluid level is decreasing.
- During the small time increment *dt*, the fluid level drops a small distance *dh*. Then, the volume of fluid removed from the tank is

$$\text{Volume removed} = -A_t dh \qquad (6\text{–}19)$$

©2005 Pearson Education South Asia Pte Ltd

## 6. Flow of Fluid and Bernoulli's Equation

### 6.9 Flow Due to Falling Head

- These two volumes must be equal. Then,

$$A_j v_j(dt) = -A_t dh \qquad (6\text{–}20)$$

- Solving for the time *dt*, we have

$$dt = \frac{-(A_t/A_j)}{v_j} dh \qquad (6\text{–}21)$$

- From Torricelli's theorem, we can substitute

$$v_j = \sqrt{2gh}.$$

$$dt = \frac{-(A_t/A_j)}{\sqrt{2gh}} dh \qquad (6\text{–}22)$$

©2005 Pearson Education South Asia Pte Ltd

## 6. Flow of Fluid and Bernoulli's Equation

### 6.9 Flow Due to Falling Head

- Rewriting to separate the terms involving *h* gives

$$dt = \frac{-(A_t/A_j)}{\sqrt{2g}} h^{-1/2} dh \qquad (6\text{–}23)$$

- The time required for the fluid level to fall from a depth $h_1$ to a depth $h_2$ can be found by integrating Eq. (6–23):

$$\int_{t_1}^{t_2} dt = \frac{-(A_t/A_j)}{\sqrt{2g}} \int_{h_1}^{h_2} h^{-1/2} dh \qquad (6\text{–}24)$$

$$t_2 - t_1 = \frac{-(A_t/A_j)}{\sqrt{2g}} \frac{\left(h_2^{1/2} - h_1^{1/2}\right)}{\frac{1}{2}} \qquad (6\text{–}25)$$

©2005 Pearson Education South Asia Pte Ltd

## 6. Flow of Fluid and Bernoulli's Equation

### 6.9 Flow Due to Falling Head

- We can reverse the two terms involving *h* and remove the minus sign.

$$t_2 - t_1 = \frac{2(A_t/A_j)}{\sqrt{2g}} (h_1^{1/2} - h_2^{1/2}) \qquad (6\text{–}26)$$

©2005 Pearson Education South Asia Pte Ltd

## 6. Flow of Fluid and Bernoulli's Equation

### Example 6.15

For the tank shown in Fig. 6.13, find the time required to drain the tank from a level of 3.0 m to 0.50 m. The tank has a diameter of 1.50 m and the nozzle has a diameter of 50 mm.

To use Eq. (6–26), the required areas are

$$A_t = \pi(1.50\ \text{m})^2/4 = 1.767\ \text{m}^2$$
$$A_j = \pi(0.05\ \text{m})^2/4 = 0.001963\ \text{m}^2$$

©2005 Pearson Education South Asia Pte Ltd

## 6. Flow of Fluid and Bernoulli's Equation

### Example 6.15

The ratio of these two areas is required:

$$\frac{A_t}{A_j} = \frac{1.767\ \text{m}^2}{0.001963\ \text{m}^2} = 900$$

Now, in Eq. (6–26),

$$t_2 - t_1 = \frac{2(A_t/A_j)}{\sqrt{2g}}(h_1^{1/2} - h_2^{1/2})$$
$$t_2 - t_1 = \frac{2(900)}{\sqrt{2(9.81\ \text{m/s}^2)}}[(3.0\ \text{m})^{1/2} - (0.5\ \text{m})^{1/2})]$$
$$t_2 - t_1 = 417\ \text{s}$$

This is equivalent to 6 min and 57 s.

©2005 Pearson Education South Asia Pte Ltd

## 6. Flow of Fluid and Bernoulli's Equation

### 6.9.1 Draining a Pressurized Tank

- If the tank in Fig. 6.13 is sealed with a pressure above the fluid, the piezometric head p/γ should be added to the actual liquid depth before completing the calculations called for in Eq. (6–25).

©2005 Pearson Education South Asia Pte Ltd

## 6. Flow of Fluid and Bernoulli's Equation

### 6.9.2 Effect of Type of Nozzle

- The development of Eq. (6–26) assumes that the diameter of the jet of fluid flowing from the nozzle is the same as the diameter of the nozzle itself.

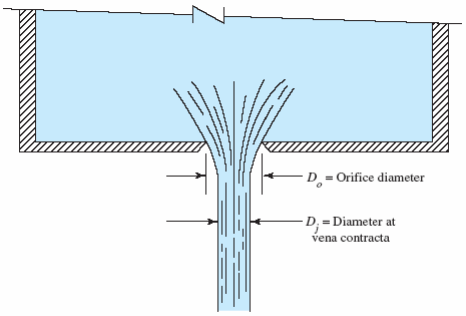

- Fig 6.14 shows the flow through a sharp-edged orifice.

©2005 Pearson Education South Asia Pte

## 6.9.2 Effect of Type of Nozzle

- The proper area $A_j$ to use for in Eq. (6–26) is that at the smallest diameter.
- This point, called the *vena contracta*, occurs slightly outside the orifice.
- For this sharp-edged orifice, $Aj = 0.62A_0$ is a good approximation.

©2005 Pearson Education South Asia Pte Ltd